Balancing Act

Name _____

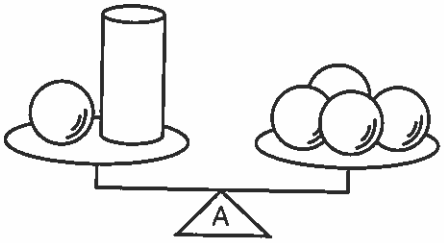

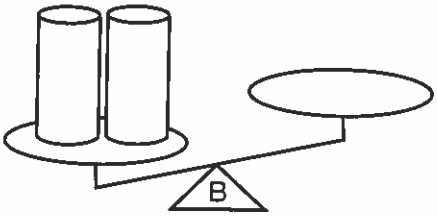

1. How many ◯s are needed to balance B? _____
2. How do you know? _____

_____

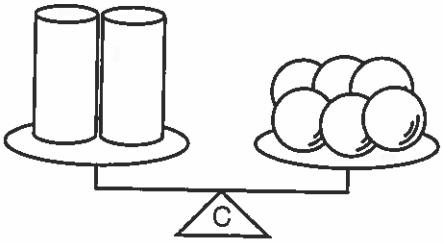

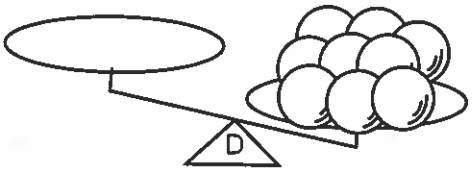

3. How many ▯s are needed to balance D? _____
4. How do you know? _____

_____

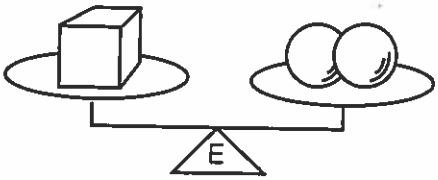

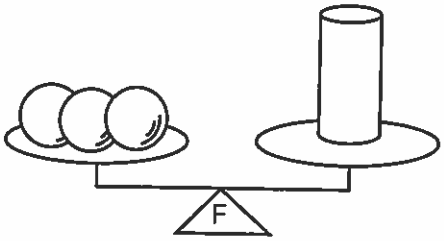

5. Look at pan balances E and F. Which is heaviest— ◯ or ▯ or ◻ ?
6. How do you know? _____

_____